Enzymes

1.

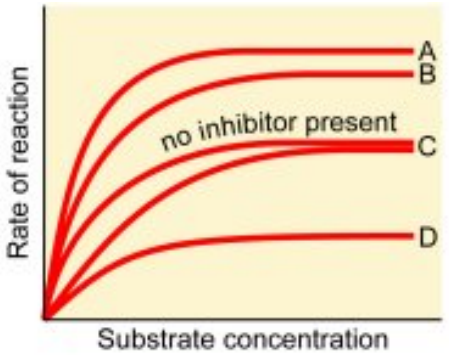

In the diagram, which letter represents the 'active site-directed inhibitor present' curve:
   - C
   - D
   - A
   - B

2. In the diagram, which letter represents the 'non-active site-directed inhibitor present' curve:
   - B
   - C
   - D
   - A

3. Enzymes used to break down proteins in biological washing powders belong to the group:
   - lactases
   - proteases
   - lipases
   - hydrolases

4. Which of the following is not a commercial advantage of enzyme immobilization:
   - the reaction can be carried out at higher temperatures
   - the thermal stability of the enzyme is increased
   - the initial cost of the enzyme is reduced
   - enzyme easily recovered from reaction mixture

5.

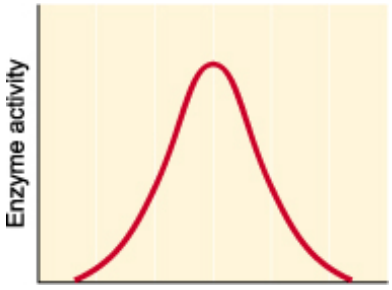

The diagram shows a typical relationship between enzyme activity and:
   - substrate concentration
   - temperature
   - pH
   - enzyme concentration

6. Chemicals (other than the substrate) that affect enzyme activity are called:
   - mobilizers
   - immobilizers
   - inhibitors
   - exhibitors

7.

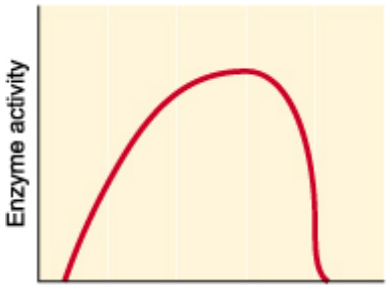

The diagram shows a typical relationship between enzyme activity and:
   - temperature
   - substrate concentration
   - enzyme concentration
   - pH

8. Enzymes act as biological:
   - solvents
   - inhibitors
   - substrates
   - catalysts

9. Enzymes speed up biochemical reactions by:
   - increasing the temperature of the reaction
   - lowering the activation energy of the reaction
   - increasing the activation energy of the reaction
   - lowering the temperature of the reaction

10. Enzymes belong to which group of chemicals:

- lipids
- polysaccharides
- saccharides
- proteins